October homework

Name:

Convert the following measurements –

1cm = 10mm

1. 10.5cm = mm
2. 1045mm = cm
3. 27.9cm = mm
4. 4.6cm = mm
5. 986mm = cm

1m = 100cm = 1000mm

Example: 5m = 500cm 5m = 5000mm

6. 8m = cm
7. 4m = cm
8. 3m = mm

9. 700cm = m

10. 560cm = m

11. 6000mm = m

12.

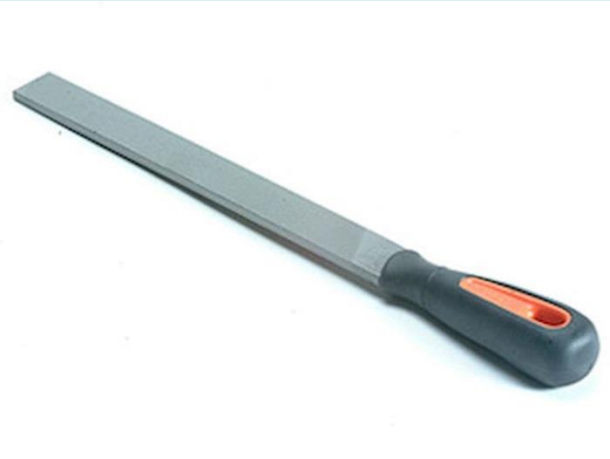

What is the name of this tool?

What does this tool do?