Write down the number the arrow is pointing at.

Name:

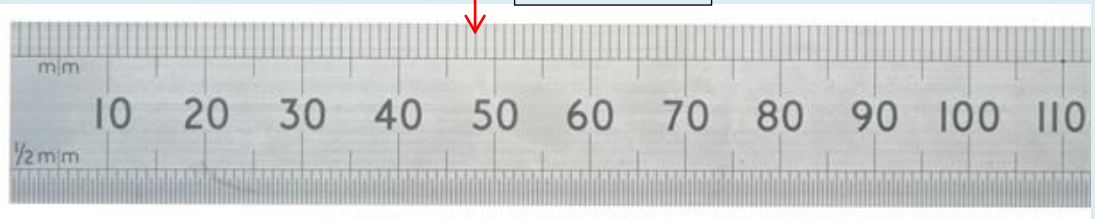

Example

48mm

1.

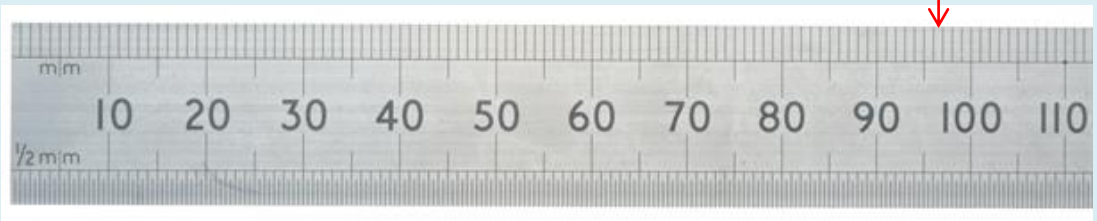

2.

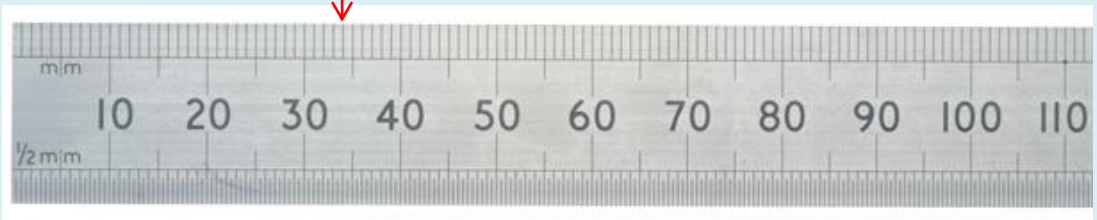

3.

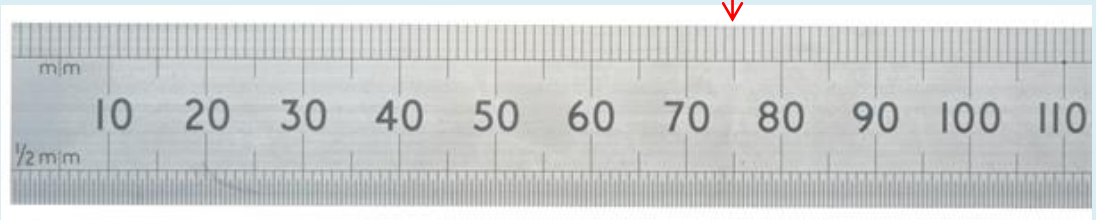

4.

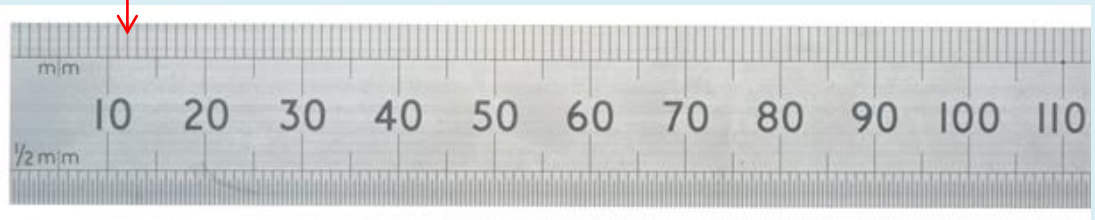

5.

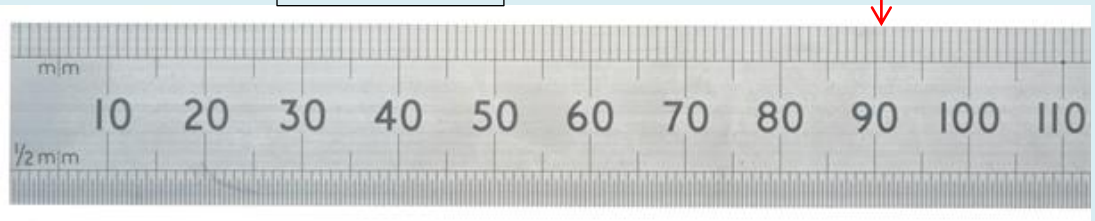
mm
10 20 30 40 50 60 70 80 90 100 110
½mm

6.

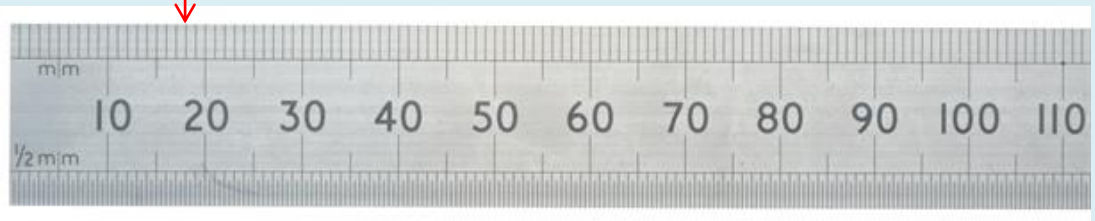
mm
10 20 30 40 50 60 70 80 90 100 110
½mm

7.

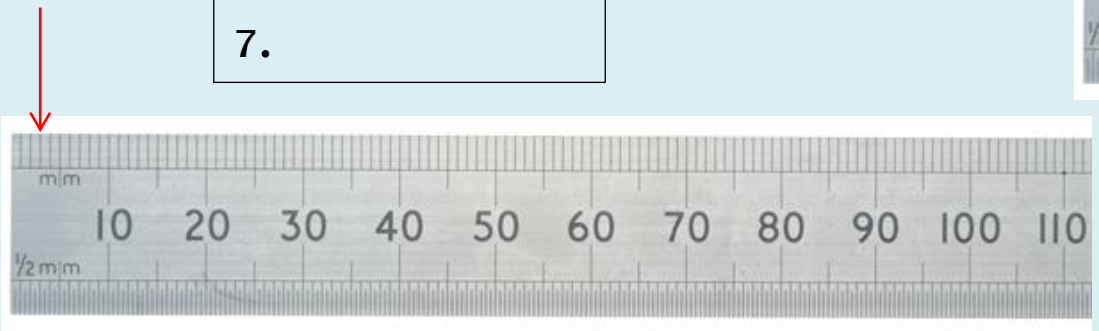
mm
10 20 30 40 50 60 70 80 90 100 110
½mm

8.

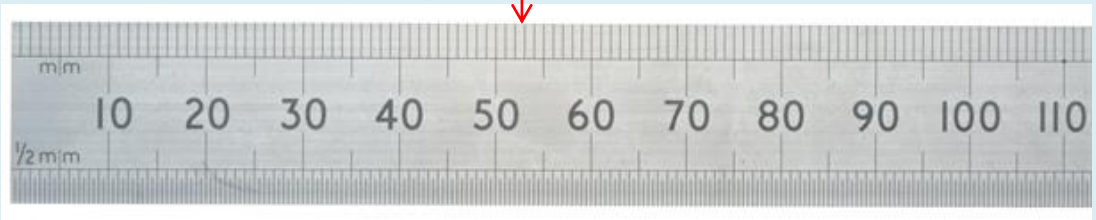
mm
10 20 30 40 50 60 70 80 90 100 110
½mm

9.

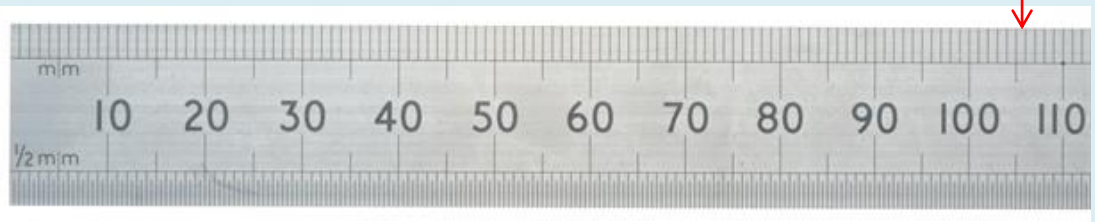
mm
10 20 30 40 50 60 70 80 90 100 110
½mm

Convert the following:

10.

<u>1cm = 10mm</u>

(a)6.7cm	=	mm	(b)11.6cm	=	mm
(c)22cm	=	mm	(d)36cm	=	mm
(e)98.6cm	=	mm	(f)0.6mm	=	cm
(g)70mm	=	cm	(h)54mm	=	cm
(i)1014mm	=	cm	(j)632mm	=	cm